Regions In The Plane

To draw a region, first you have to sketch the curve.

1) If $<$ or $>$ use a dotted line

2) If $\leq$ or $\geq$ use a solid line

3) Circle the point of intersection if it is NOT included (i.e. one is $<$ or $>$)

To calculate the region, test a point NOT on the curve.

e.

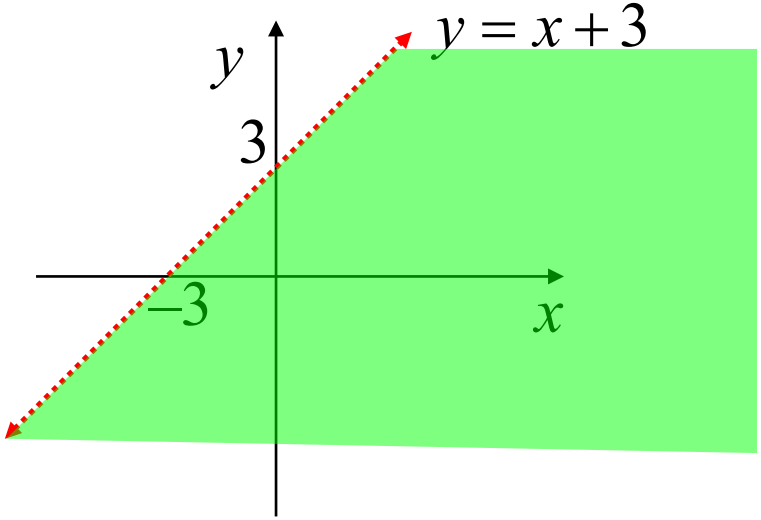

g. (i) $y < x + 3$

test $(0,0)$

$0 < 3$ ✓

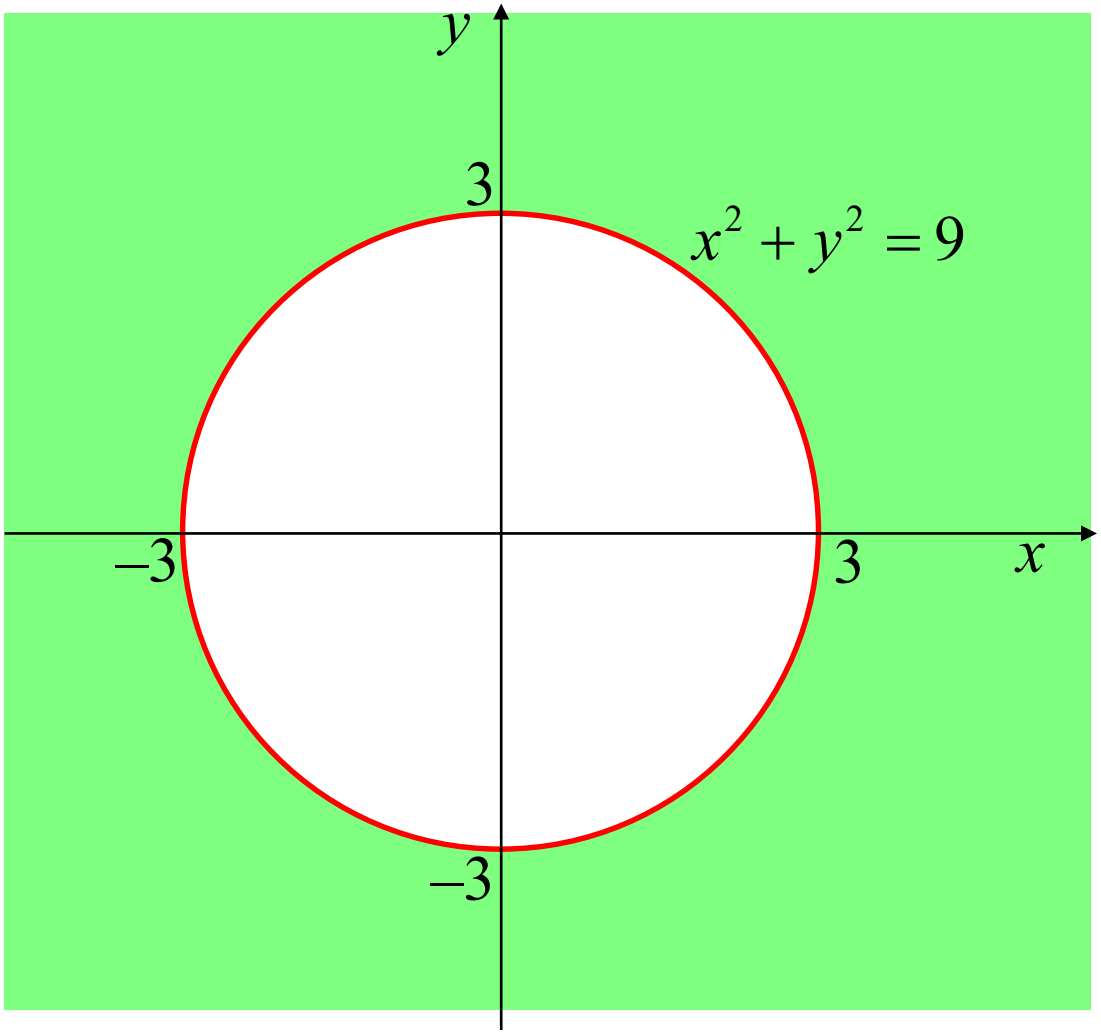

$(ii)\ x^2 + y^2 \geq 9$

test $(0,0)$

$0^2 + 0^2 \geq 9$

$0 \geq 9$ ✗

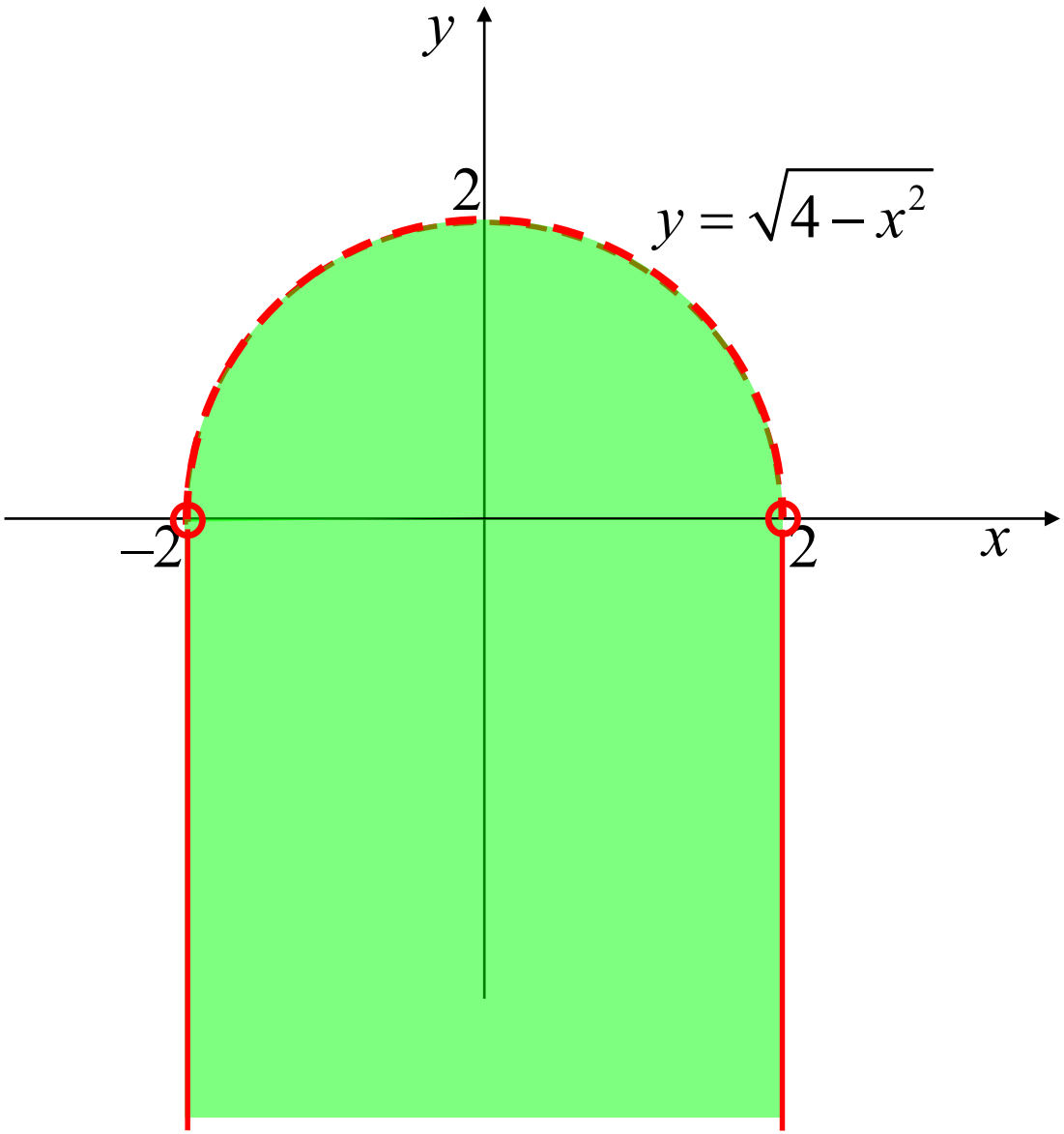

$(ii)\ y < \sqrt{4 - x^2}$

test $(0,0)$

$0 < \sqrt{4 - 0^2}$

$0 < 2$ ✓

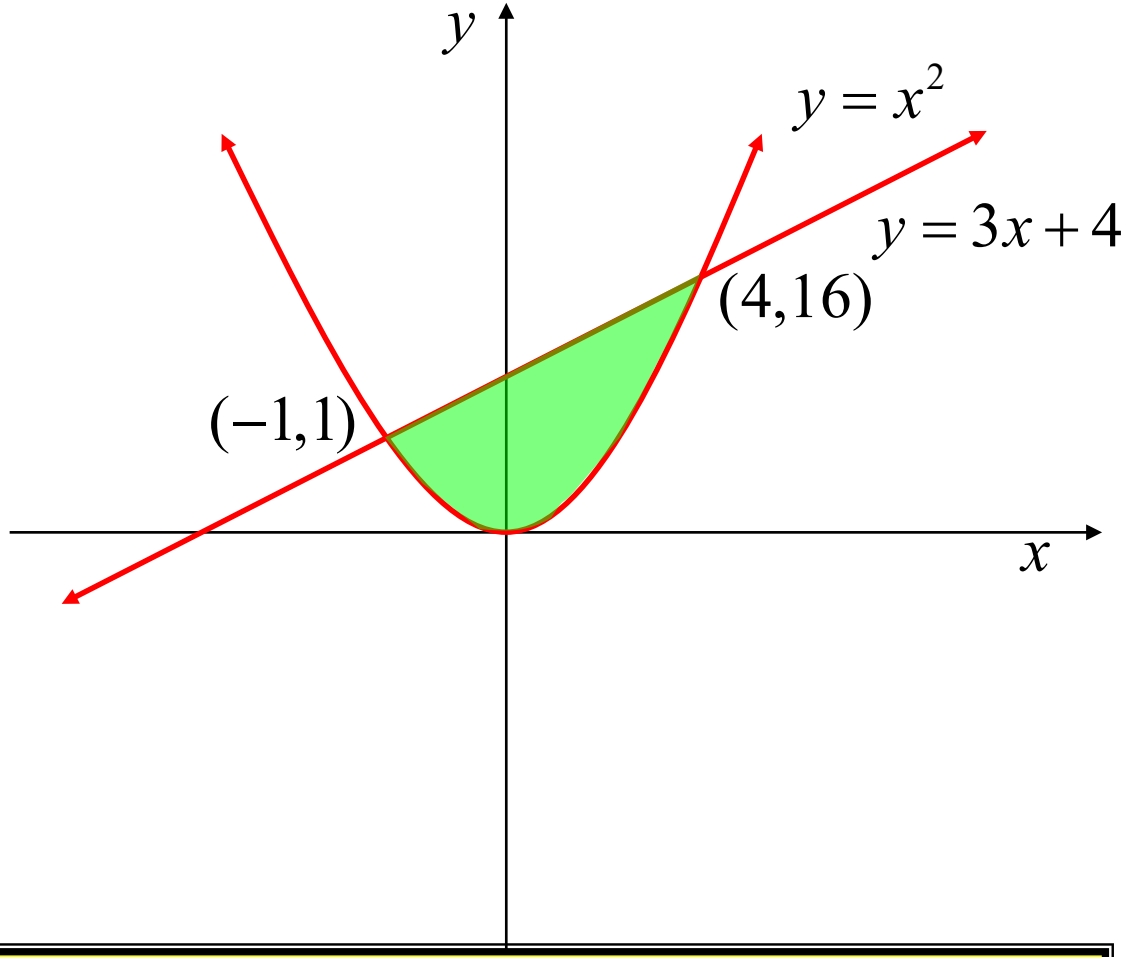

$(iv)\ y \geq x^2$ and $y \leq 3x+4$

$y \geq x^2$

test $(0,1)$

$0 \leq 1^2$

$0 \leq 1$ ✓

$y \leq 3x+4$

test $(0,0)$

$0 \leq 0+4$

$0 \leq 4$ ✓

point of intersection

$$x^2 = 3x+4$$

$$x^2 - 3x - 4 = 0$$

$$(x+1)(x-4) = 0$$

$$x = -1 \text{ or } x = 4$$

Exercise 3F; 3ac, 4d, 5bd, 6bc, 7, 10, 12a, 15a, 18, 19, 20, 22, 23